Name: Mathematics Homework 8

See if you can answer the following questions:

1.

Calculate 62 – 23.7

Show your working and put your answer in the box on the right.

2.

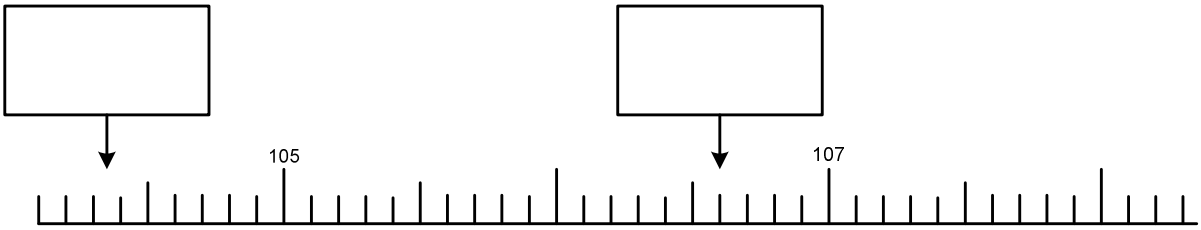

Write the numbers, as decimals, indicated by the arrows.

3.

Calculate 51 + 23.7 + 1.85 + 63.51 + 1.005

Show your working and put your answer in the box on the right.

4.

Write 109.83 in words.

5.

Smallest

Largest

1.623 16.203 16.302 16.32

162.03 16.23

6.

Round the following to the nearest...

| Number | Nearest whole | Nearest 10 | Nearest 100 | Nearest 1000 |
|---|---|---|---|---|
| 1372.46 | | | | |
| 5620.37 | | | | |

7.

Choose which box to put each digit in to make the closest number to **235** that you can make. You must use all the digits. You can only use each digit the number of times it appears on the cards at the bottom.

1 2 3 4 5

8.

Write six hundred and twenty point nine five in figures.

9.

David went shopping for his mum. He bought 2.5 kg of potatoes, 0.5 kg of carrots and a loaf of brown bread. How much change did he get from £10?

Price List

Carrots per kg ……80p
Potatoes per kg ….70p
White bread …… £1.35
Brown bread ..... £1.40
Apples per kg …… 90p

£

Show your working and put your answer in the box on the right.

10.

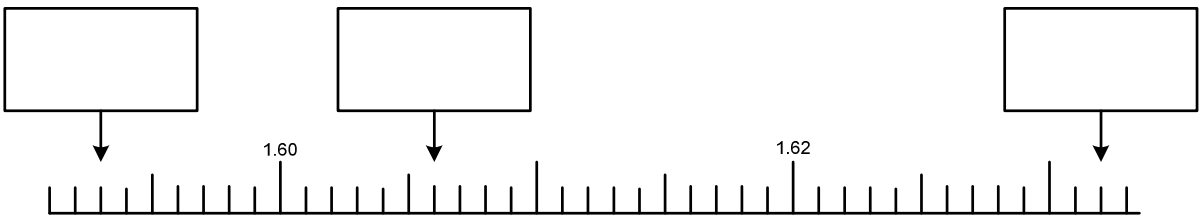

Write the numbers, as decimals, indicated by the arrows.